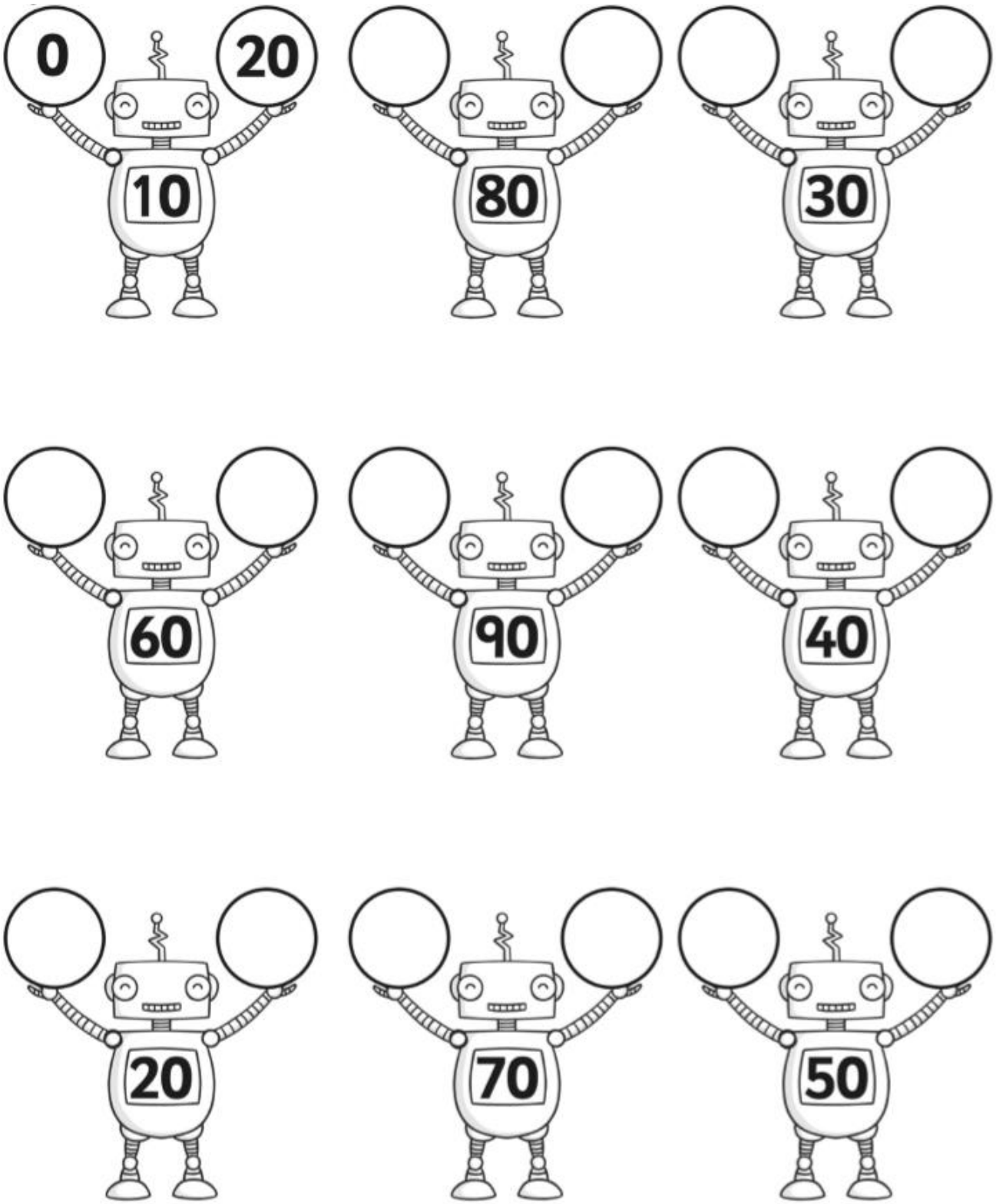

Y1 - Can you find ten more and ten less than the number in the robot's tummy?

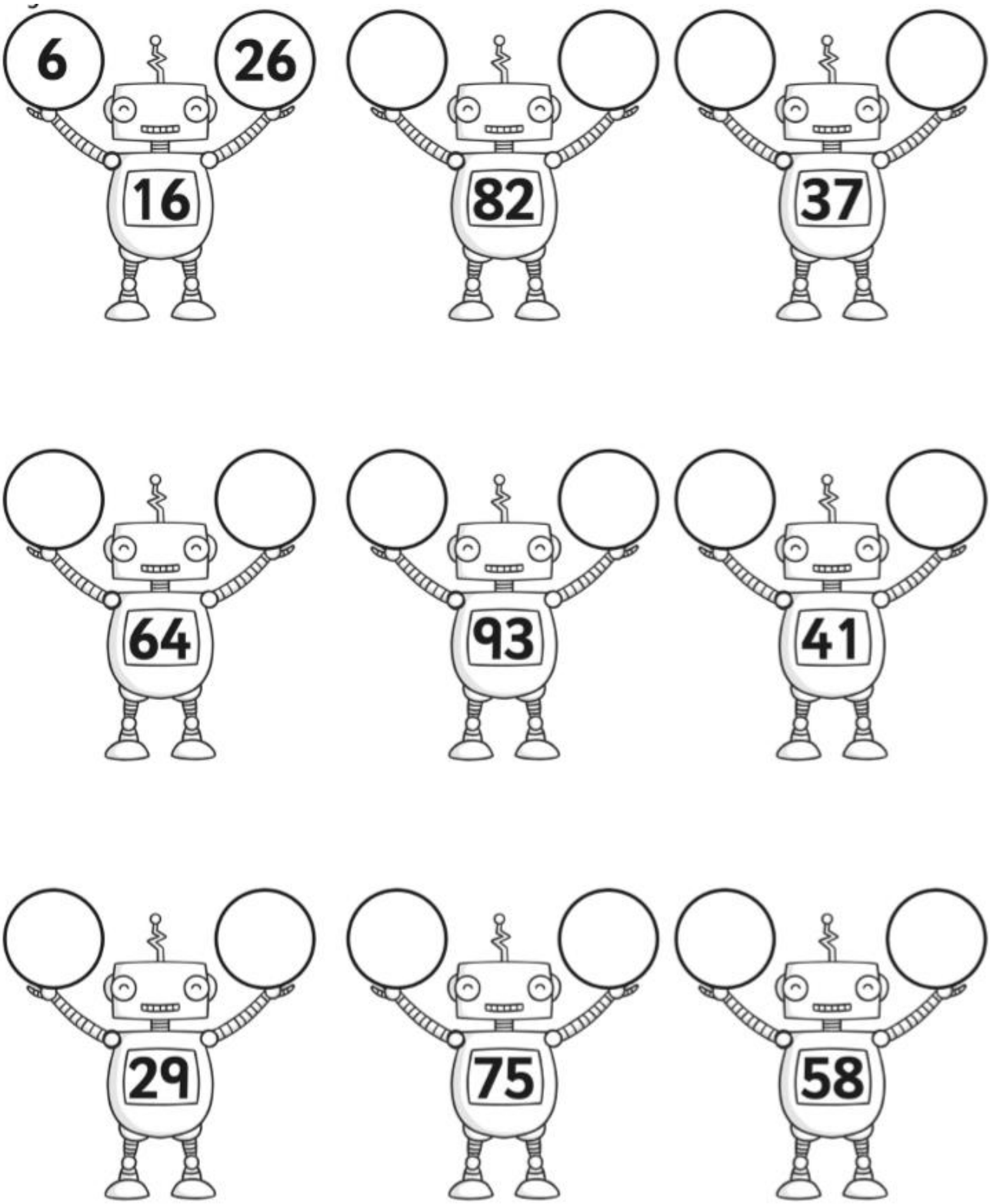

Y2 - Can you find ten more and ten less than the number in the robot's tummy?